Name:_____ Date:_____

Counting Money- Quarters and Dimes

Add the coins.

1. 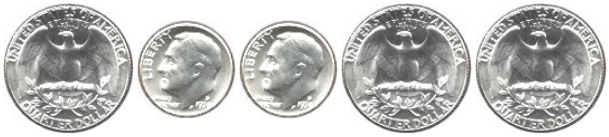
= 95¢

2. 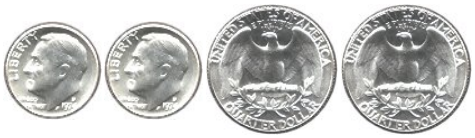
= 70¢

3. 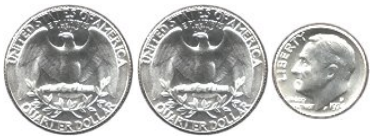
= 60¢

4. 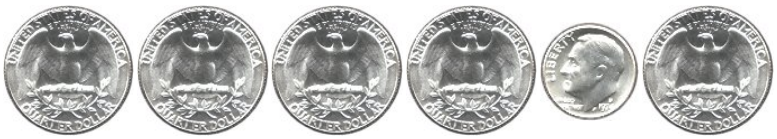
= 135¢

5. 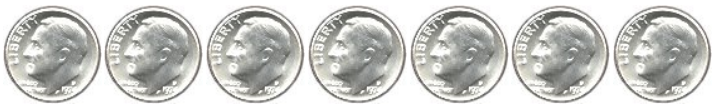
= 70¢

6. 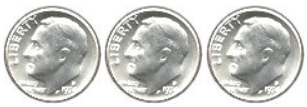
= 30¢

7. 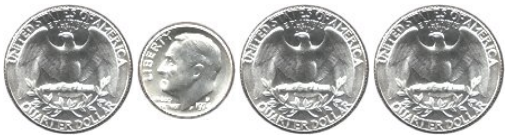
= 85¢

8. 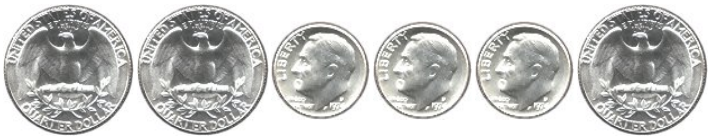
= 105¢