Name:_____ Date:_____

Counting Money- Quarters and Dimes

Add the coins.

1. 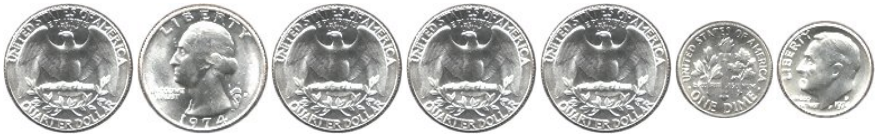 = _____

_____ _____ _____ _____ _____ ____ ____

2. 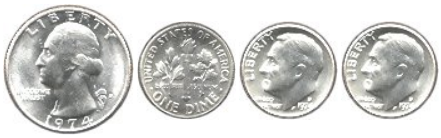 = _____

_____ ____ ____ ____

3. 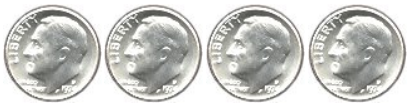 = _____

____ ____ ____ ____

4. 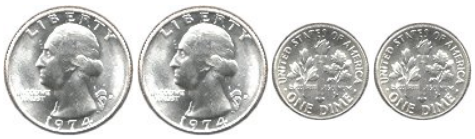 = _____

_____ _____ ____ ____

5. 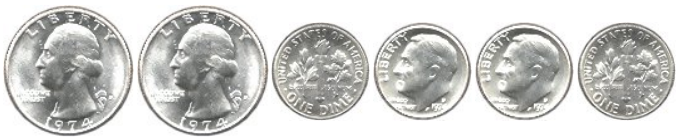 = _____

_____ _____ ____ ____ ____ ____

6. 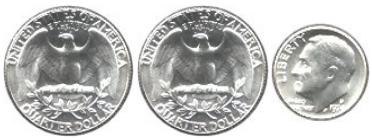 = _____

_____ _____ ____

7. 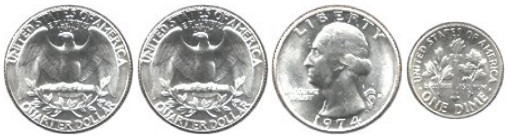 = _____

_____ _____ _____ ____

8. 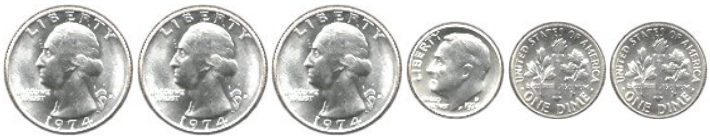 = _____

_____ _____ _____ ____ ____ ____