Name:_____ Date:_____

Counting Money- Quarters and Dimes

Add the coins.

1. 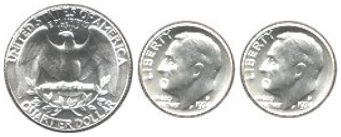 = 45¢

2. 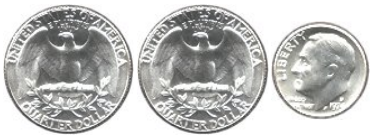 = 60¢

3. 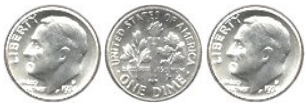 = 30¢

4. 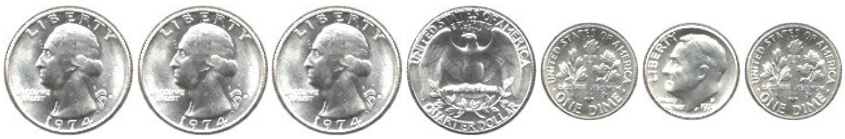 = 130¢

5. 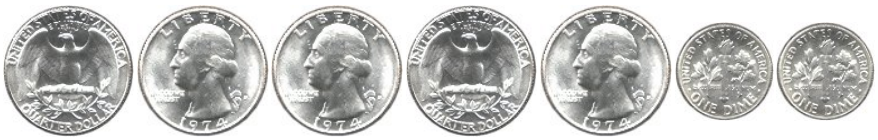 = 145¢

6. 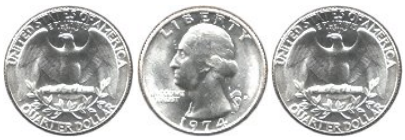 = 75¢

7. 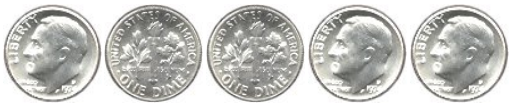 = 50¢

8. 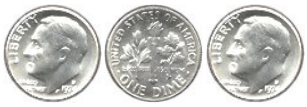 = 30¢