Name:_____ Date:_____

Counting Money- Quarters and Dimes

Add the coins.

1. 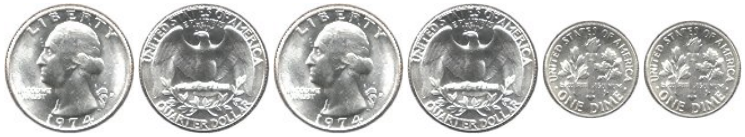 = 120¢

2. 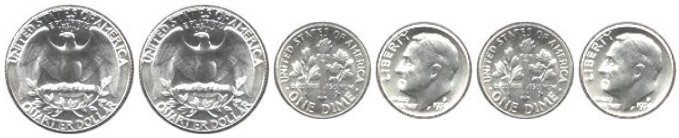 = 90¢

3. 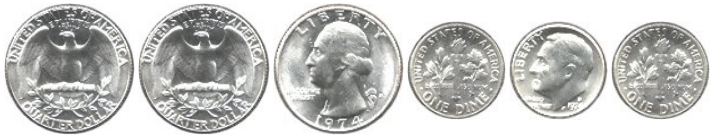 = 105¢

4. 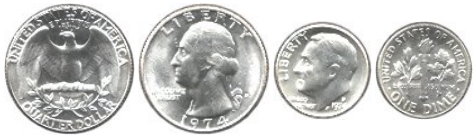 = 70¢

5. 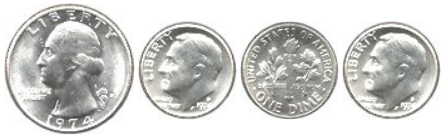 = 55¢

6. 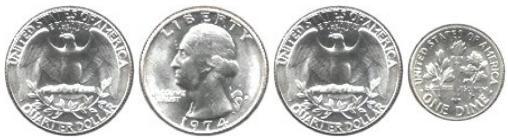 = 85¢

7. 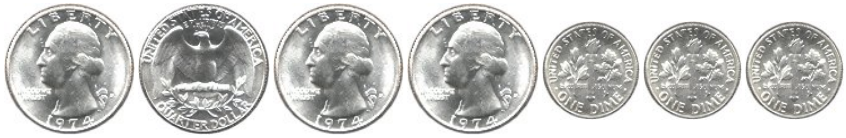 = 130¢

8. 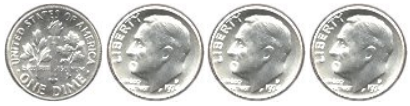 = 40¢

9. 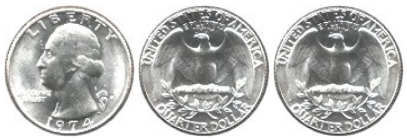 = 75¢

10. 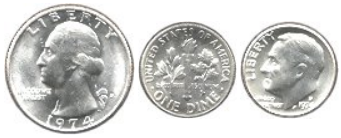 = 45¢