Name:_____ Date:_____

Counting Money- Quarters and Dimes

Add the coins.

1. 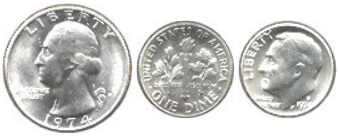 = 45¢

2. 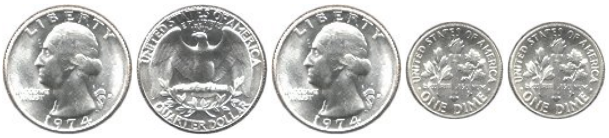 = 95¢

3. 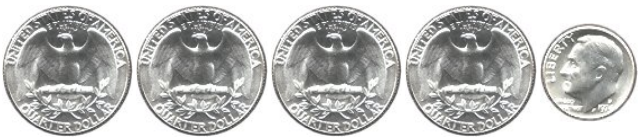 = 110¢

4. 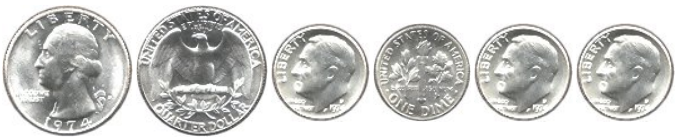 = 90¢

5. 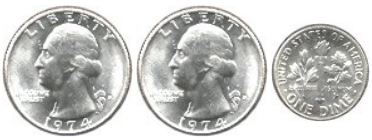 = 60¢

6. 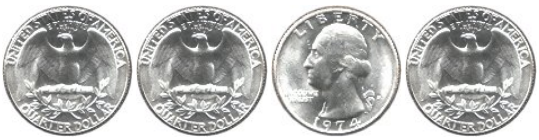 = 100¢

7. 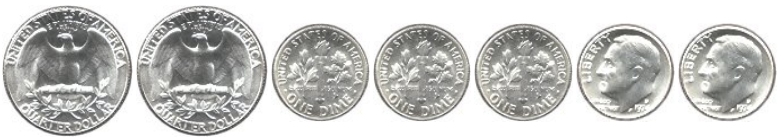 = 100¢

8. 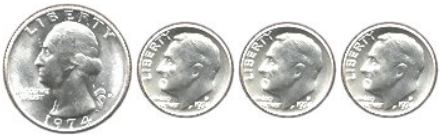 = 55¢

9. 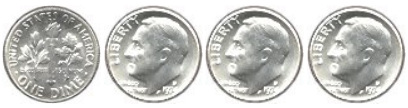 = 40¢

10. 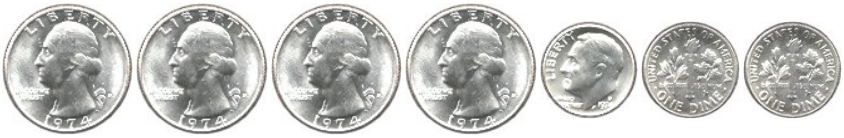 = 130¢