Name:_____ Date:_____

Counting Money- Quarters and Pennies

Add the coins.

1. 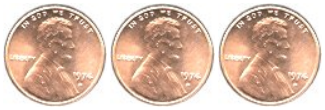
= 3¢

2. 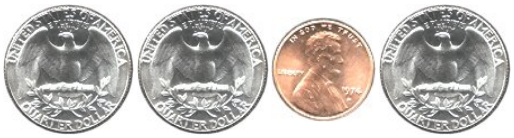
= 76¢

3. 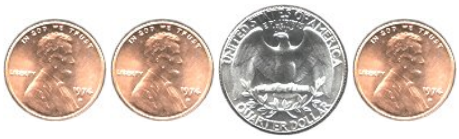
= 28¢

4. 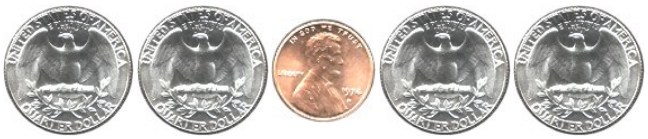
= 101¢

5. 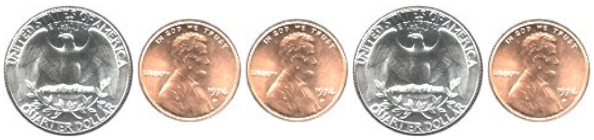
= 53¢

6. 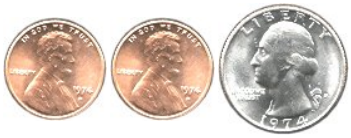
= 27¢

7. 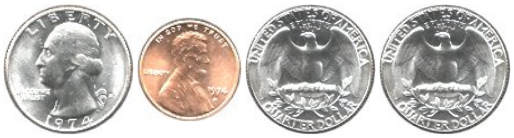
= 76¢

8. 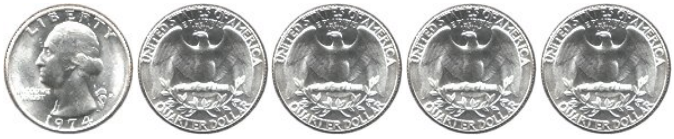
= 125¢