Name:_____ Date:_____

Counting Money- Quarters and Pennies

Add the coins.

1. 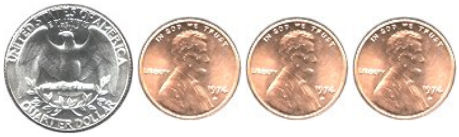 = 28¢

2. 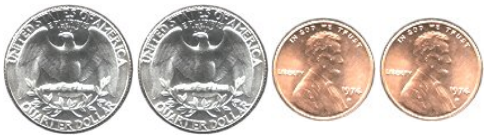 = 52¢

3. 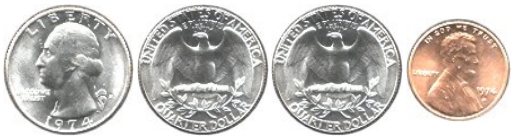 = 76¢

4. 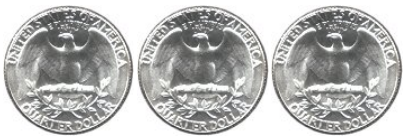 = 75¢

5. 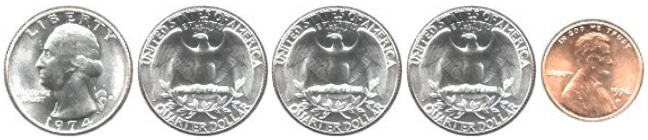 = 101¢

6. 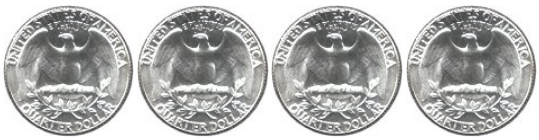 = 100¢

7. 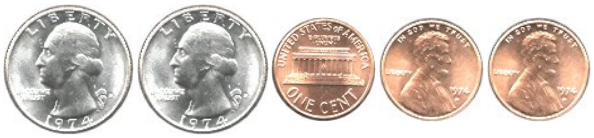 = 53¢

8. 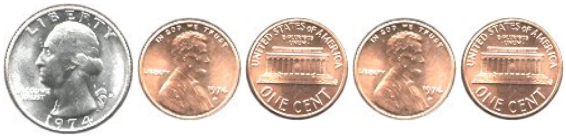 = 29¢