Name:_____ Date:_____

Counting Money- Quarters and Pennies

Add the coins.

1. 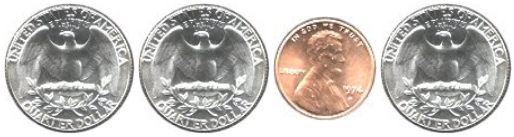 = 76¢

2. 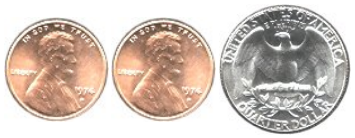 = 27¢

3. 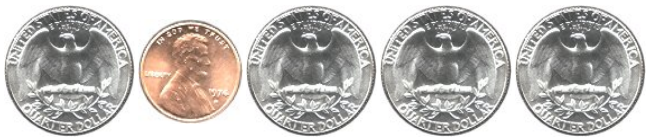 = 101¢

4. 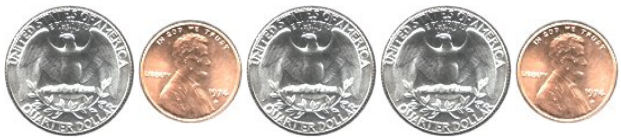 = 77¢

5. 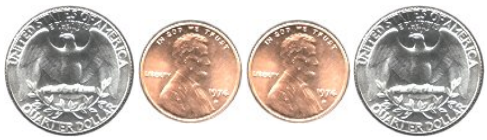 = 52¢

6. 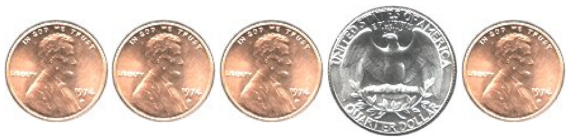 = 29¢

7. 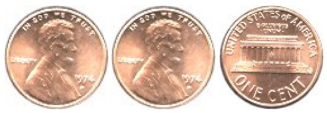 = 3¢

8. 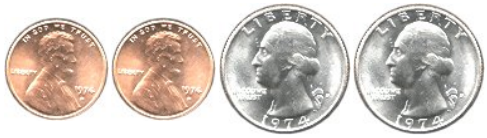 = 52¢

9. 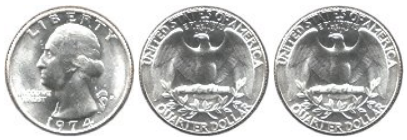 = 75¢

10. 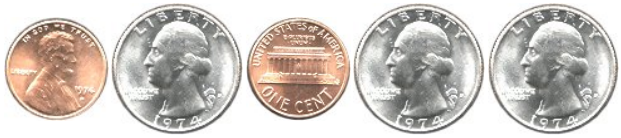 = 77¢