Name:_____ Date:_____

Counting Money- Dimes, Nickels, and Pennies

Add the coins.

1. 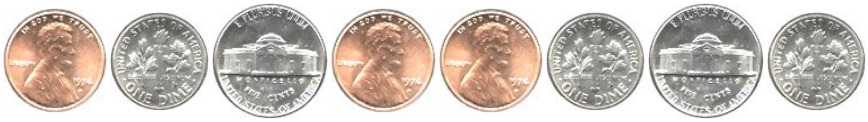 = 43¢

2. 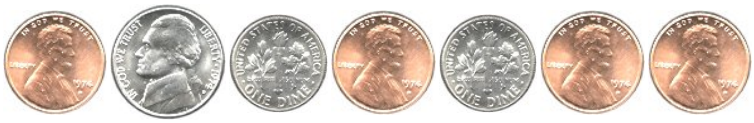 = 29¢

3. 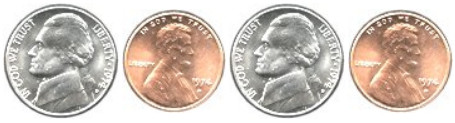 = 12¢

4. 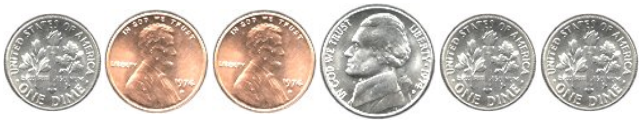 = 37¢

5. 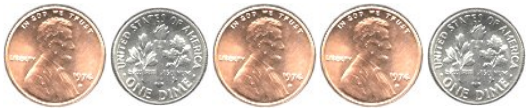 = 23¢

6. 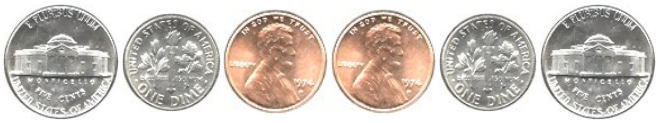 = 32¢

7. 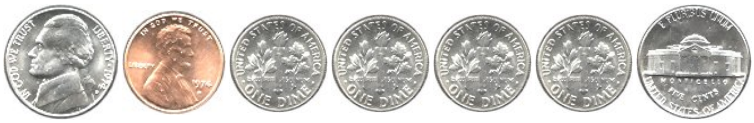 = 51¢

8. 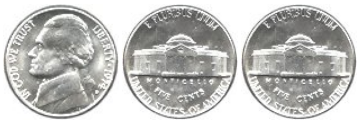 = 15¢