Name:_____ Date:_____

Counting Money- Dimes and Nickels

Add the coins.

1. 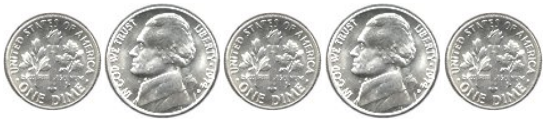 = 40¢

2. 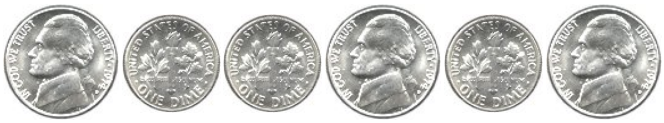 = 45¢

3. 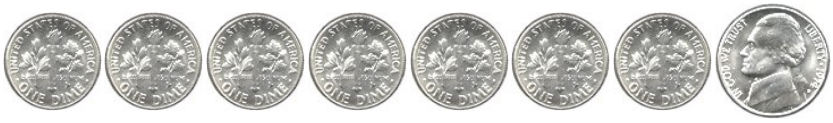 = 75¢

4. 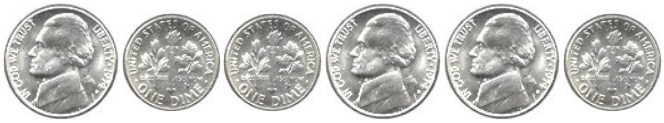 = 45¢

5. 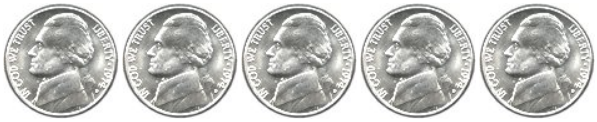 = 25¢

6. 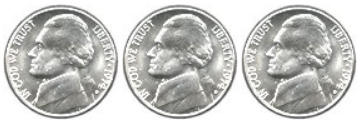 = 15¢

7. 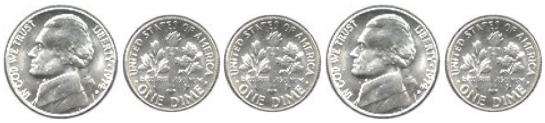 = 40¢

8. 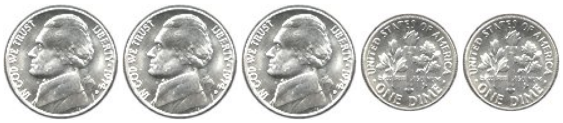 = 35¢