Name:_____ Date:_____

Counting Money- Dimes and Pennies

Add the coins.

1. 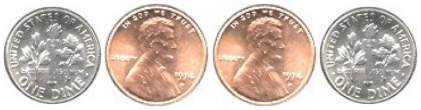 = _____

____ ____ ____ ____

2. 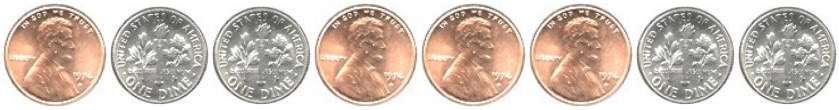 = _____

____ ____ ____ ____ ____ ____ ____ ____

3. 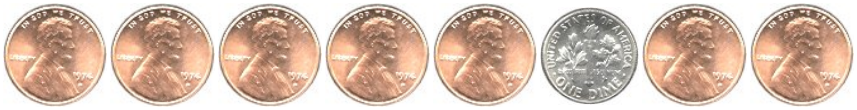 = _____

____ ____ ____ ____ ____ ____ ____ ____

4. 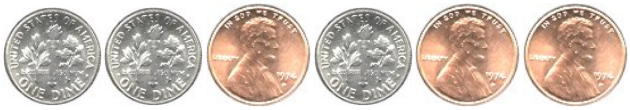 = _____

____ ____ ____ ____ ____ ____

5. 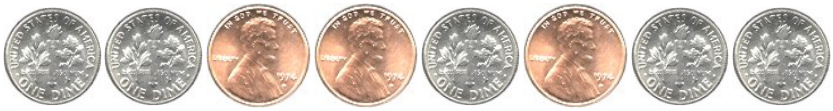 = _____

____ ____ ____ ____ ____ ____ ____ ____

6. 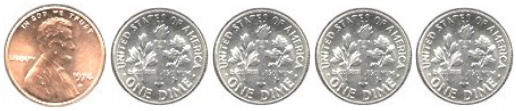 = _____

____ ____ ____ ____ ____

7. 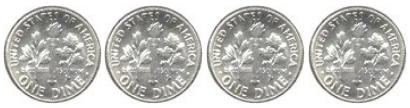 = _____

____ ____ ____ ____

8. 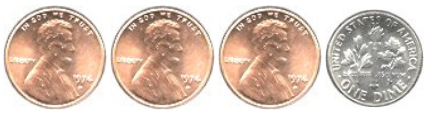 = _____

____ ____ ____ ____