Name:_____ Date:_____

# Counting Money- Dimes and Pennies

Add the coins.

1. 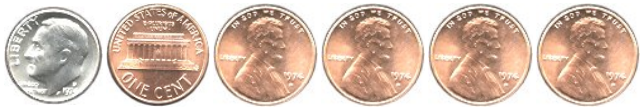 = 15¢

2. 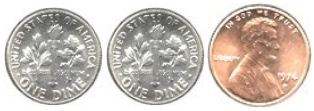 = 21¢

3. 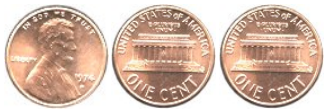 = 3¢

4. 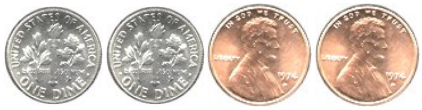 = 22¢

5. 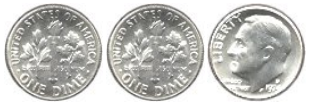 = 30¢

6. 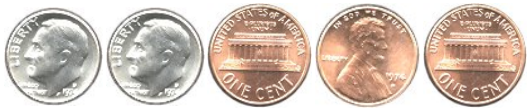 = 23¢

7. 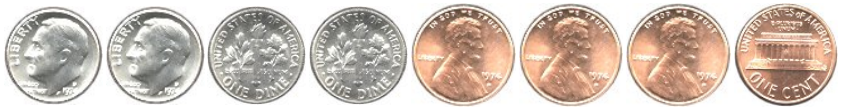 = 44¢

8. 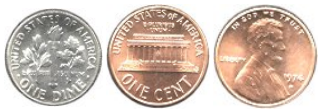 = 12¢

9. 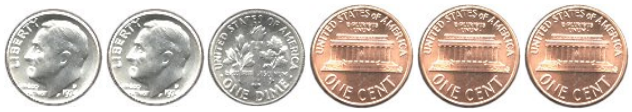 = 33¢

10. 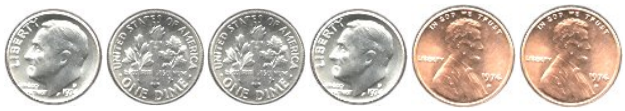 = 42¢