Name:_____ Date:_____

Counting Money- Nickels and Pennies

Add the coins.

1. 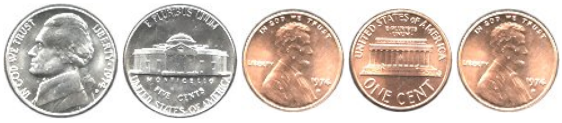 = 13¢

2. 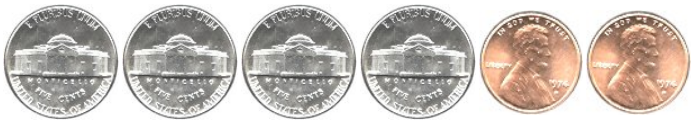 = 22¢

3. 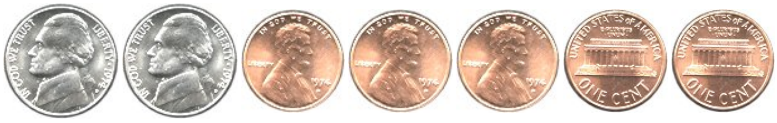 = 15¢

4. 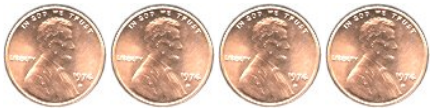 = 4¢

5. 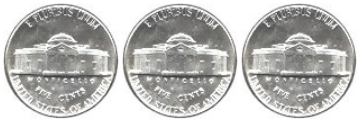 = 15¢

6. 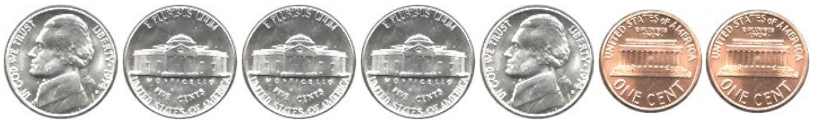 = 27¢

7. 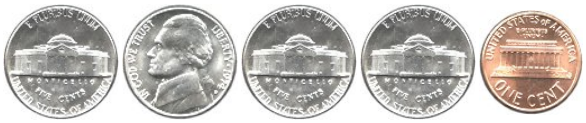 = 21¢

8. 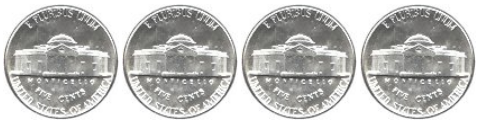 = 20¢