Name:_____Date:_____

# Counting Money- Pennies

Add the coins.

1. 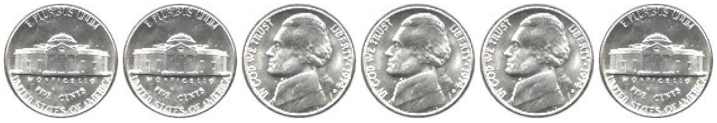 = $0.30

2. 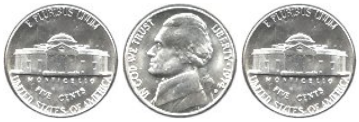 = $0.15

3. 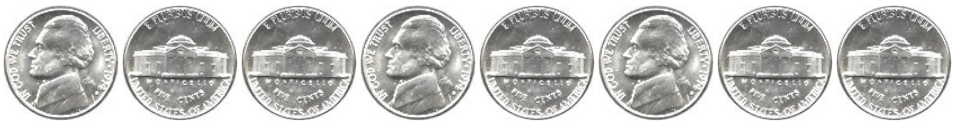 = $0.40

4. 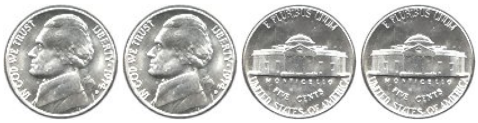 = $0.20

5. 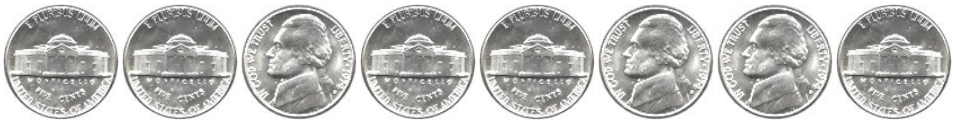 = $0.40

6. 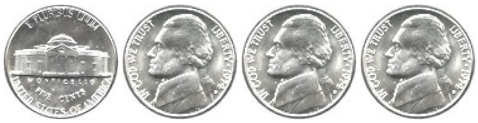 = $0.20

7. 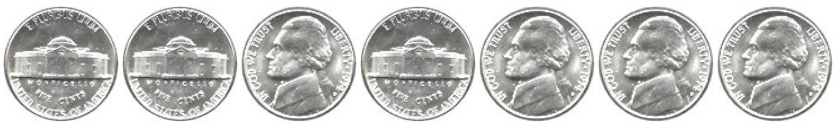 = $0.35

8. 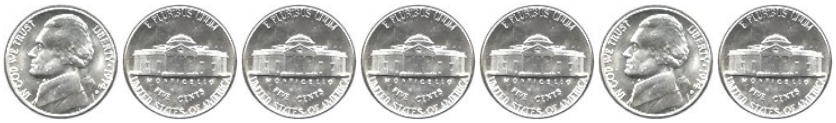 = $0.35