Name:_____ Date:_____

Counting Money- Nickels and Pennies

Add the coins.

1. 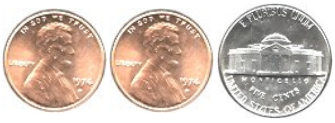 = 7¢

2. 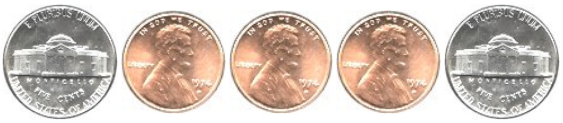 = 13¢

3. 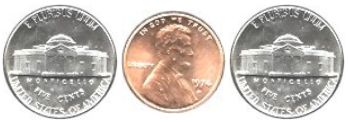 = 11¢

4. 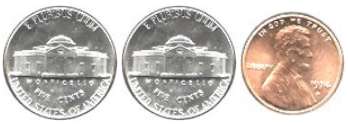 = 11¢

5. 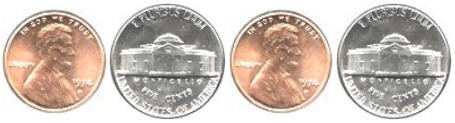 = 12¢

6. 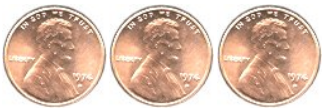 = 3¢

7. 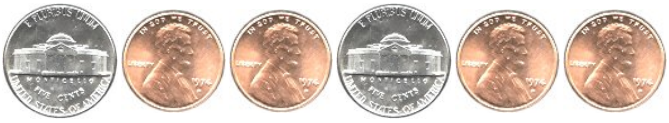 = 14¢

8. 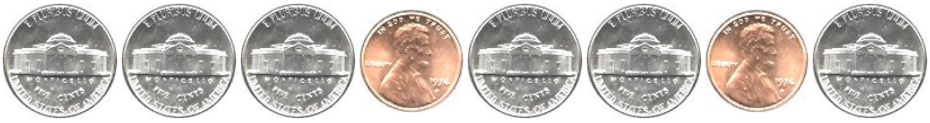 = 32¢

9. 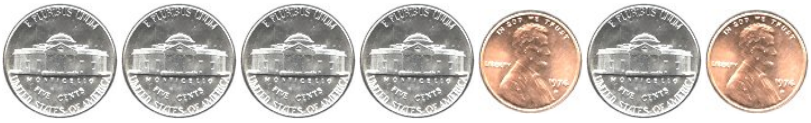 = 27¢

10. 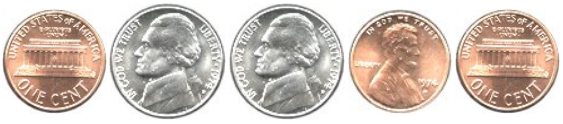 = 13¢