Name:_____ Date:_____

Counting Money- Quarters, Nickels, Dimes, and Pennies

Add the coins.

1. 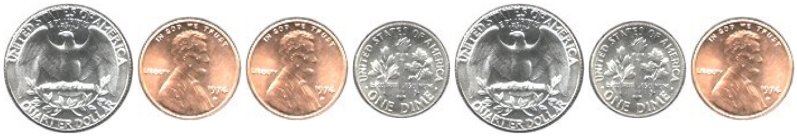 = _____

_____ _____ _____ _____ _____ _____ _____

2. 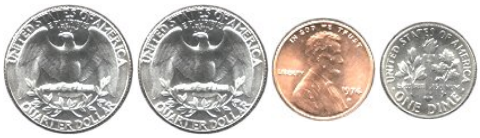 = _____

_____ _____ _____ _____

3. 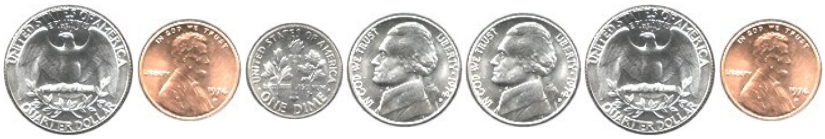 = _____

_____ _____ _____ _____ _____ _____ _____

4. 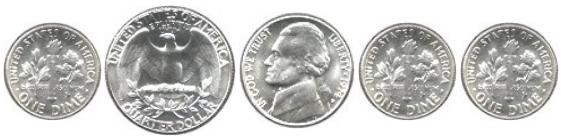 = _____

_____ _____ _____ _____ _____

5. 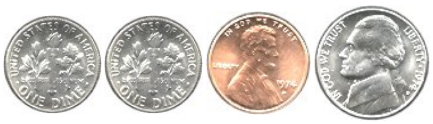 = _____

_____ _____ _____ _____

6. 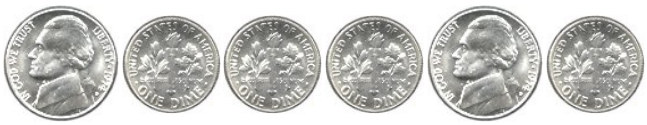 = _____

_____ _____ _____ _____ _____ _____

7. 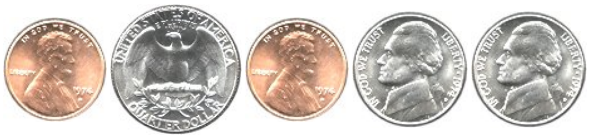 = _____

_____ _____ _____ _____ _____

8. 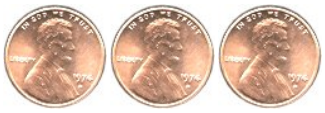 = _____

_____ _____ _____