Name:_____ Date:_____

Counting Money- Quarters, Nickels, Dimes, and Pennies

Add the coins.

1. 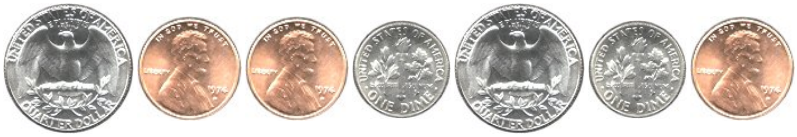 = 73¢

2. 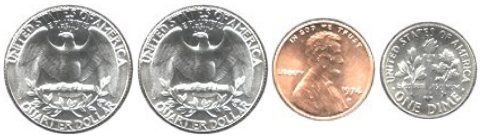 = 61¢

3. 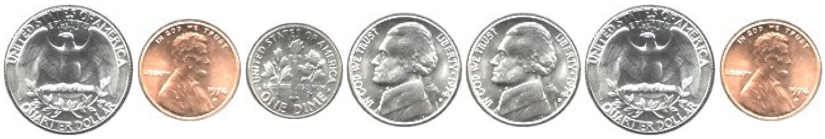 = 72¢

4. 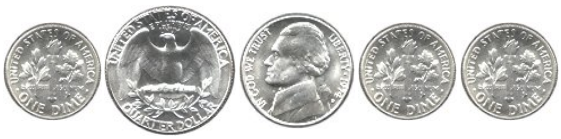 = 60¢

5. 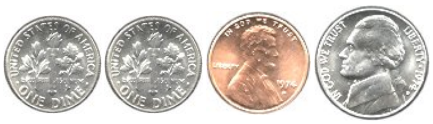 = 26¢

6. 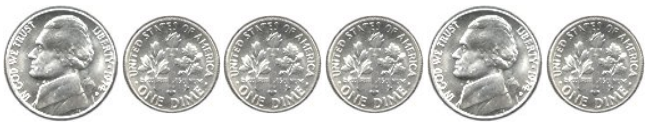 = 50¢

7. 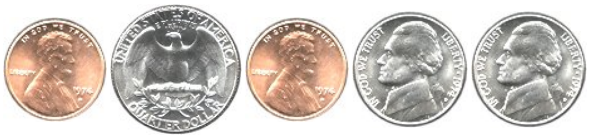 = 37¢

8. 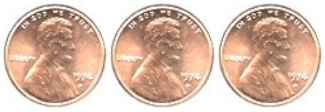 = 3¢