Name:_____ Date:_____

Counting Money- Quarters, Nickels, Dimes, and Pennies

Add the coins.

1. 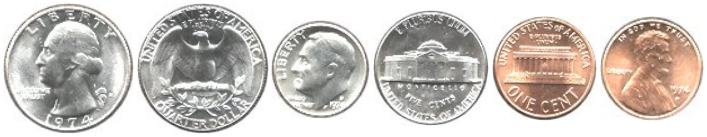

= _____

_____ _____ _____ _____ _____ _____

2. 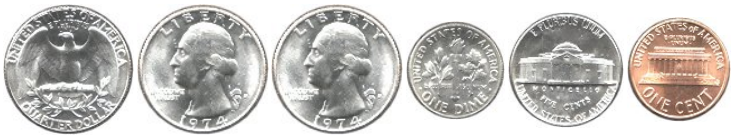

= _____

_____ _____ _____ _____ _____ _____

3. 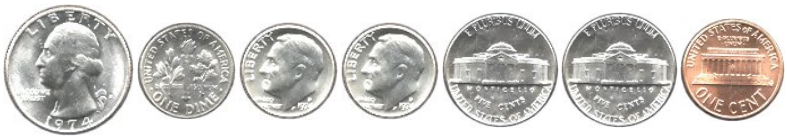

= _____

_____ _____ _____ _____ _____ _____ _____

4. 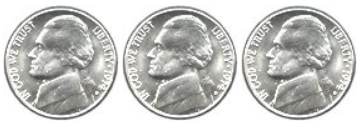

= _____

_____ _____ _____

5. 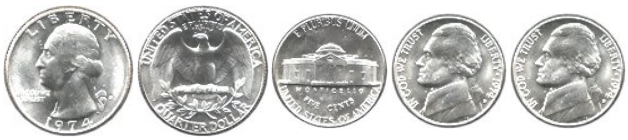

= _____

_____ _____ _____ _____ _____

6. 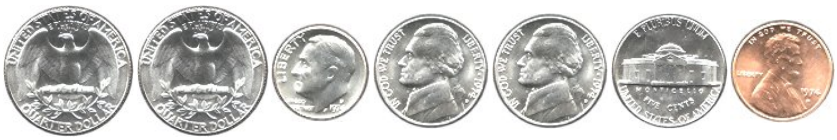

= _____

_____ _____ _____ _____ _____ _____ _____

7. 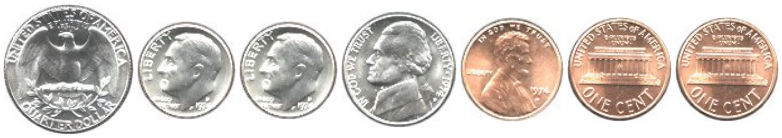

= _____

_____ _____ _____ _____ _____ _____ _____

8. 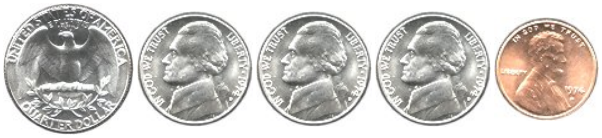

= _____

_____ _____ _____ _____ _____