Name:_____ Date:_____

Counting Money- Quarters, Nickels, Dimes, and Pennies

Add the coins.

1. 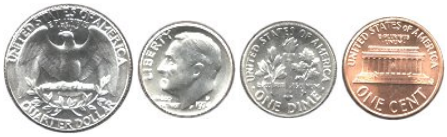 = 46¢

2. 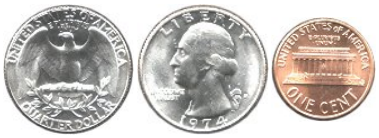 = 51¢

3. 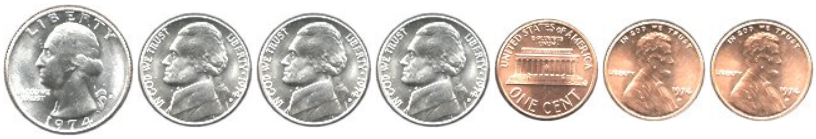 = 43¢

4. 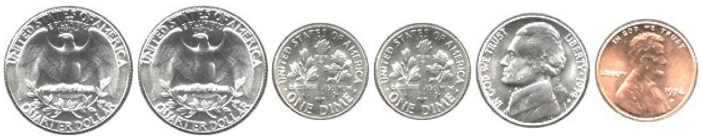 = 76¢

5. 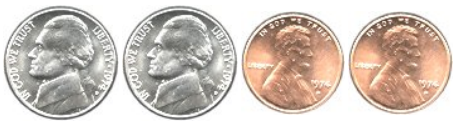 = 12¢

6. 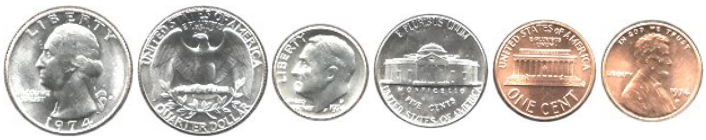 = 67¢

7. 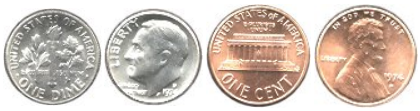 = 22¢

8. 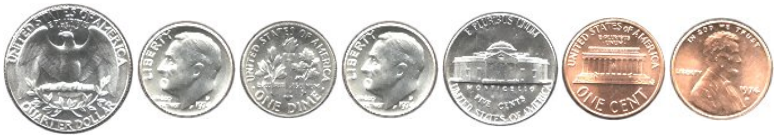 = 62¢