Name:_____ Date:_____

Counting Money- Quarters, Nickels, and Dimes

Add the coins.

1. 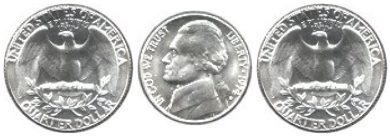 = _____

_____ _____ _____

2. 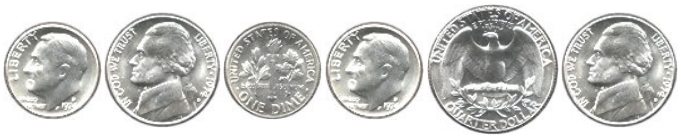 = _____

____ _____ _____ ____ _____ _____

3. 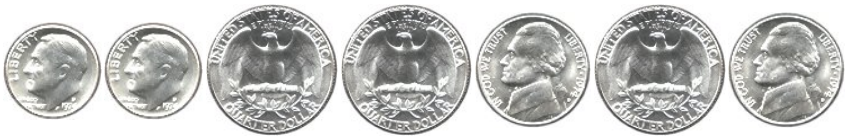 = _____

____ ____ _____ _____ _____ _____ _____

4. 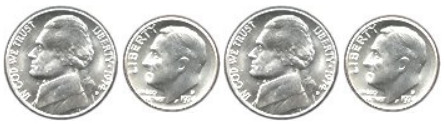 = _____

_____ ____ _____ ____

5. 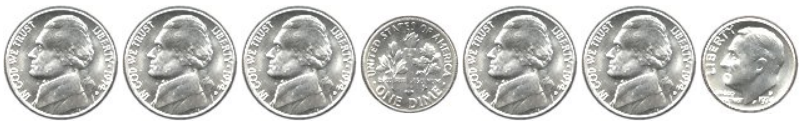 = _____

_____ _____ _____ ____ _____ _____ ____

6. 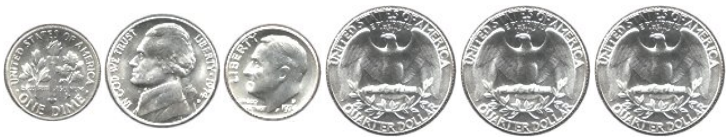 = _____

____ _____ ____ _____ _____ _____

7. 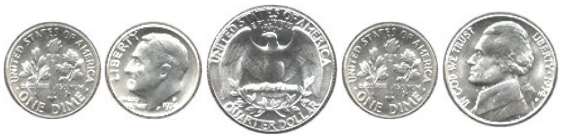 = _____

____ ____ _____ ____ _____

8. 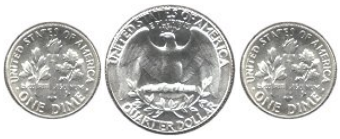 = _____

____ _____ ____