Name:_____ Date:_____

Counting Money- Quarters, Nickels, and Dimes

Add the coins.

1. 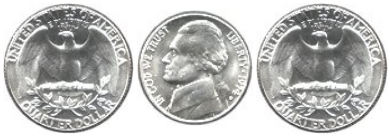 = 55¢

2. 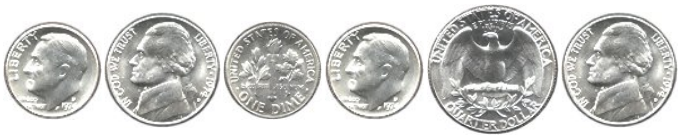 = 65¢

3. 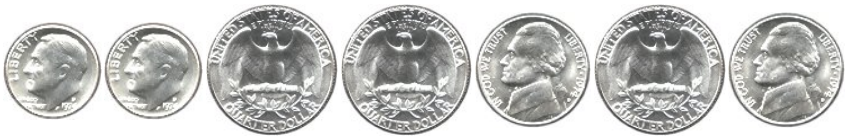 = 105¢

4. 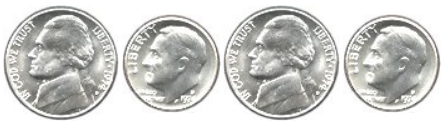 = 30¢

5. 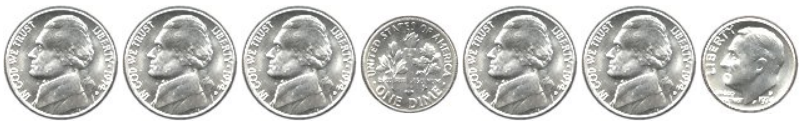 = 45¢

6. 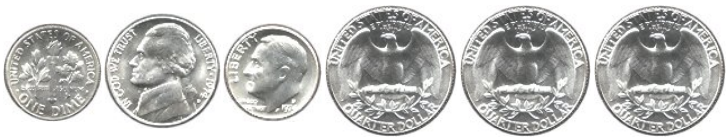 = 100¢

7. 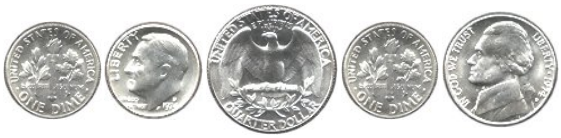 = 60¢

8. 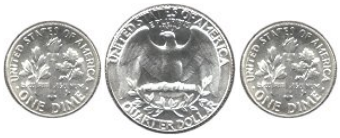 = 45¢