Name:_____ Date:_____

Counting Money- Quarters, Nickels, and Dimes

Add the coins.

1. 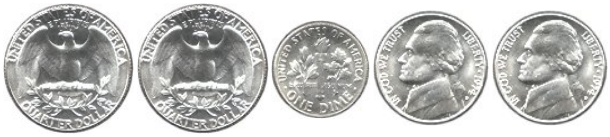 = 70¢

2. 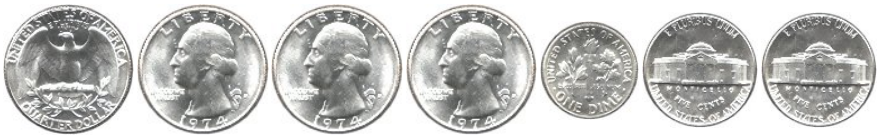 = 120¢

3. 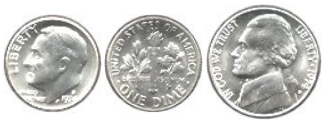 = 25¢

4. 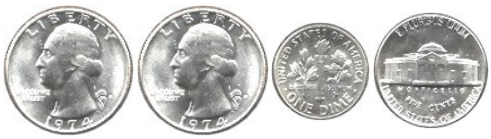 = 65¢

5. 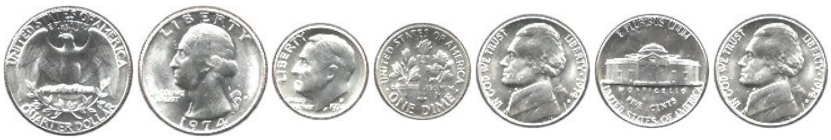 = 85¢

6. 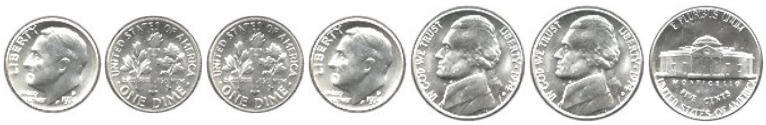 = 55¢

7. 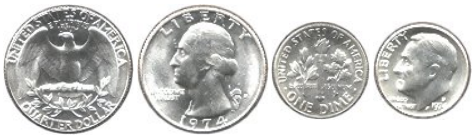 = 70¢

8. 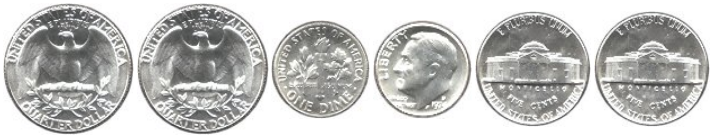 = 80¢