Name:_____ Date:_____

Telling Time- Quarter Hour

Write the time on the clock.

1. 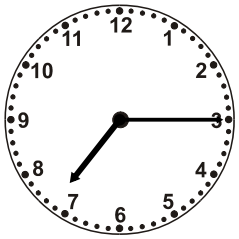
7:15

2. 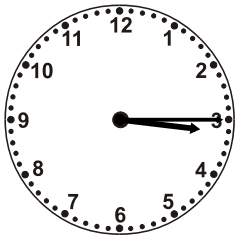
3:15

3. 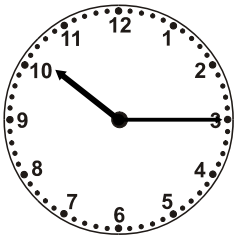
10:15

4. 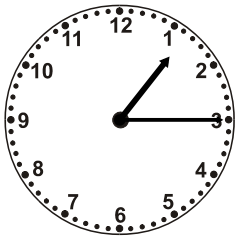
1:15

5. 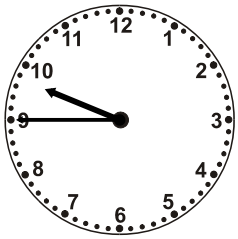
9:45

6. 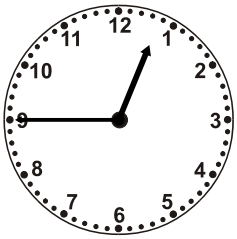
12:45

7. 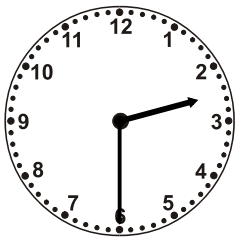
2:30

8. 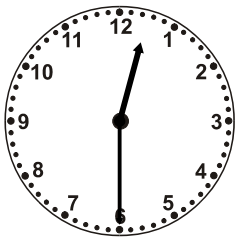
12:30

9. 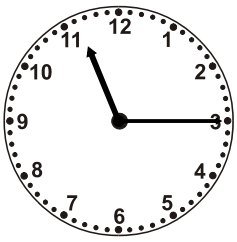
11:15

10. 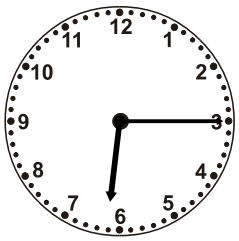
6:15

11. 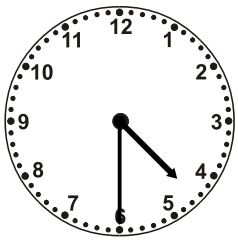
4:30

12. 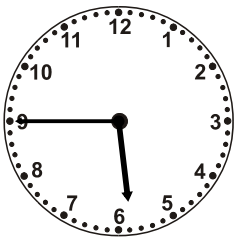
5:45

13. 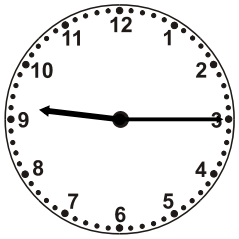
9:15

14. 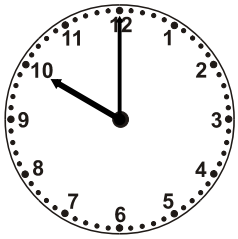
10:00

15. 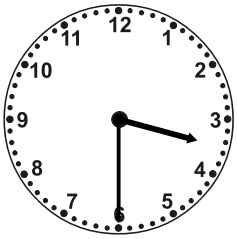
3:30