Name:_____ Date:_____

Telling Time- Hours

Write the time on the clock.

1. 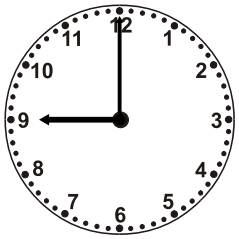

2. 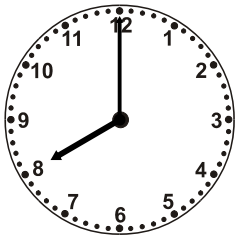

3. 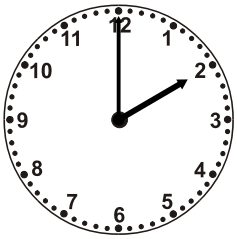

4. 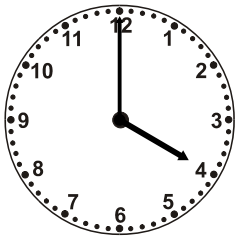

5. 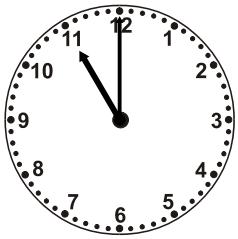

6. 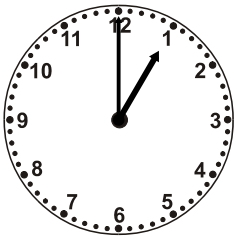

7. 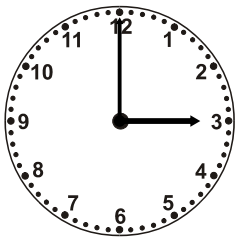

8. 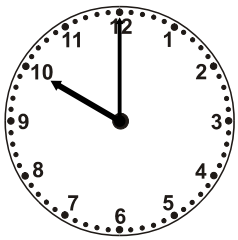

9. 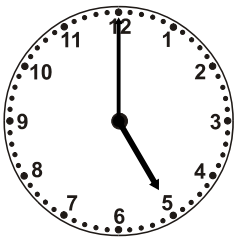

10. 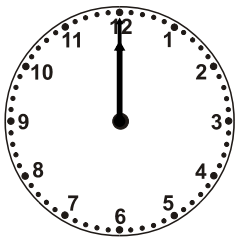

11. 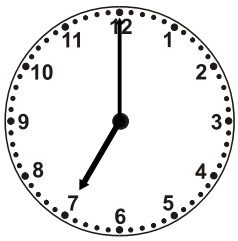

12. 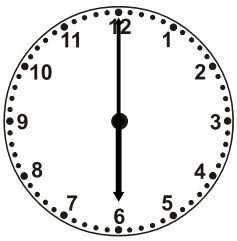

13. 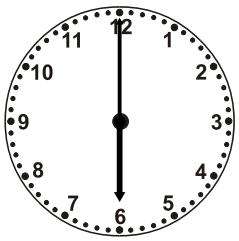

14. 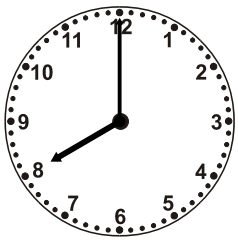

15. 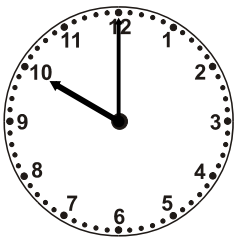