Name:_____ Date:_____

Telling Time- Five Minutes

Write the time on the clock.

1.

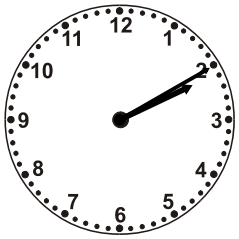

2.

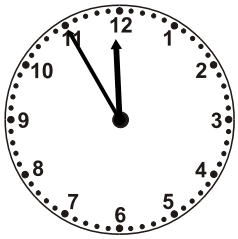

3.

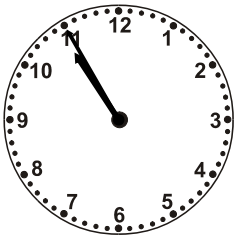

4.

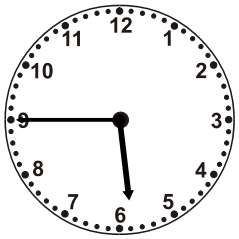

5.

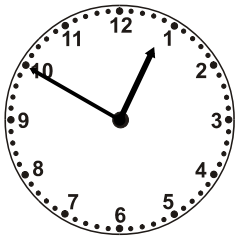

6.

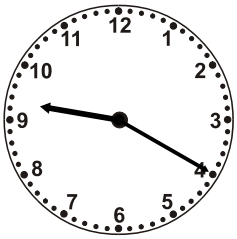

7.

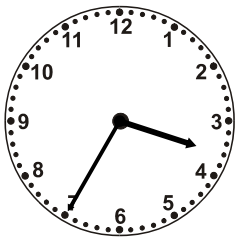

8.

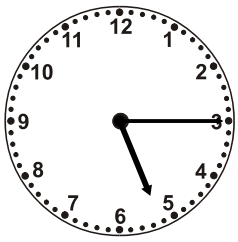

9.

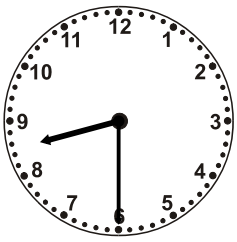

10.

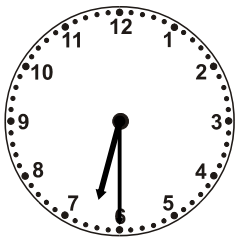

11.

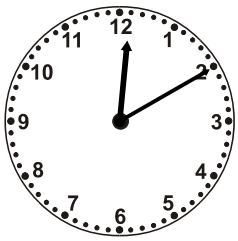

12.

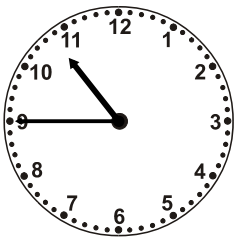

13.

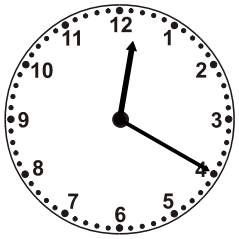

14.

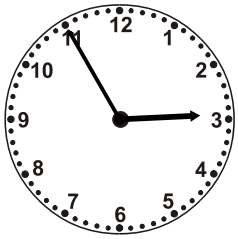

15.

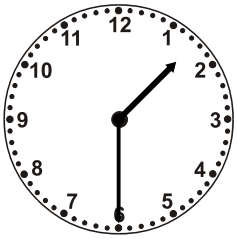